Aşağıdaki şekillerin boyalı kısımlarının bütünün ne kadarını belirttiğini "bütün, yarım" ifadelerinden uygun olanını yazarak belirtiniz.

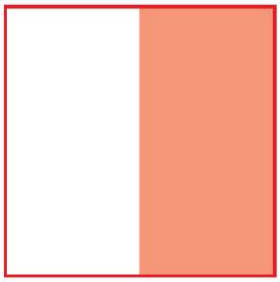

Yarım

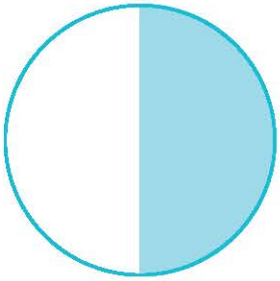

.....

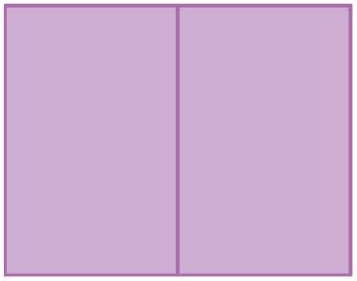

.....

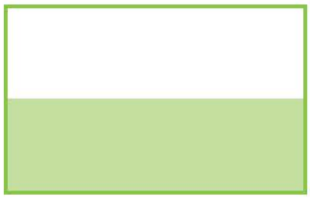

.....

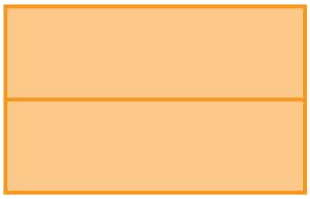

.....

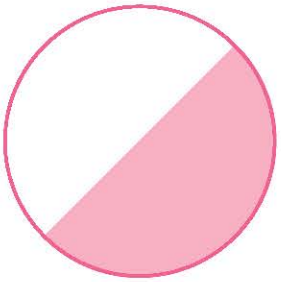

.....

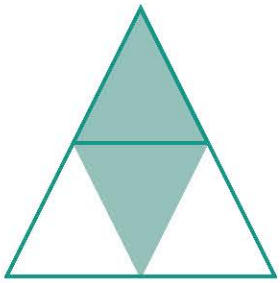

.....

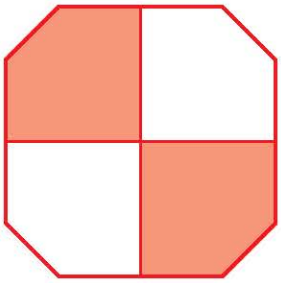

.....

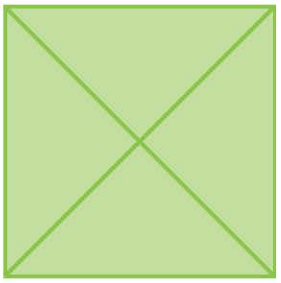

.....

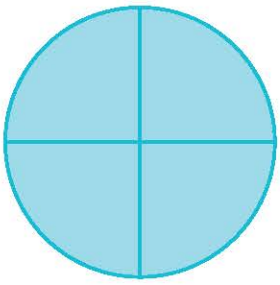

.....

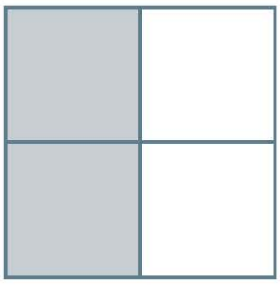

.....

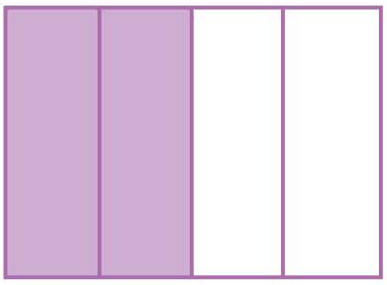

.....