Aşağıda verilen elma gruplarındaki elmalardan kaç bütün elma oluşur? Altlarına yazınız.

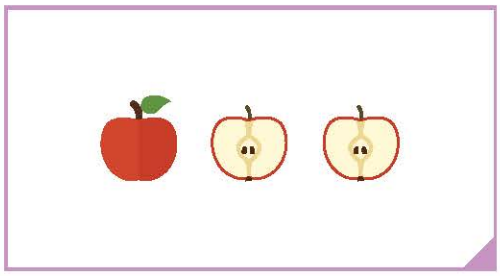

İki Elma

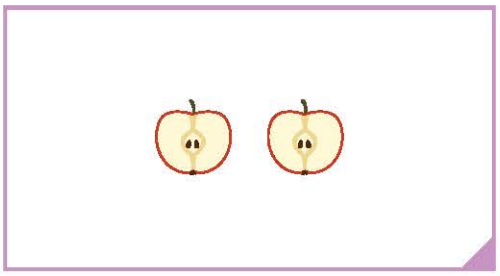

.....

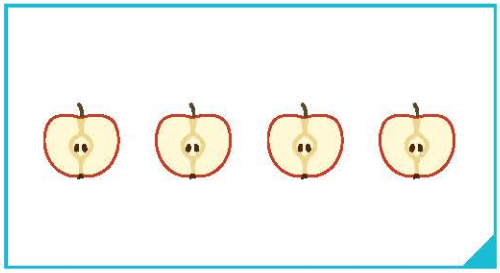

.....

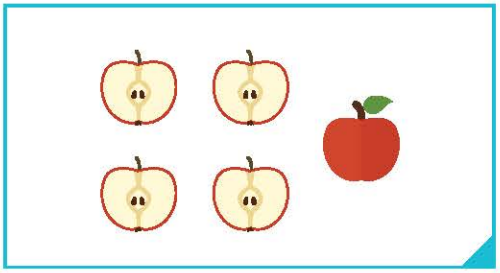

.....

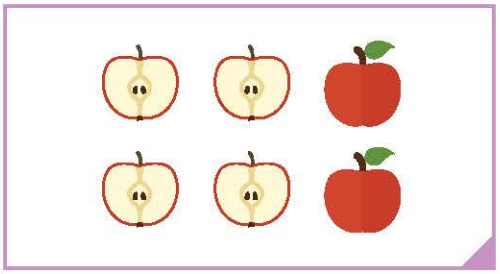

.....

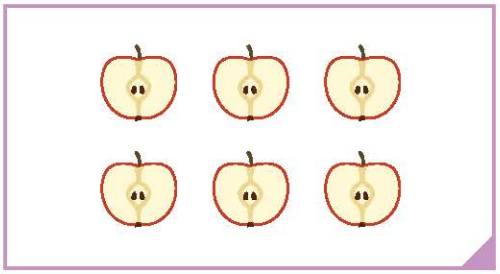

.....

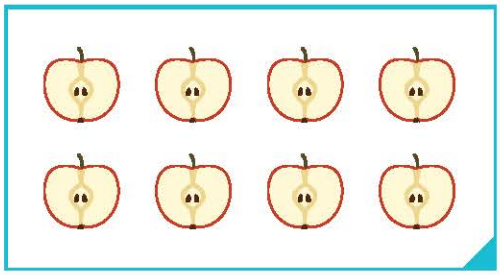

.....

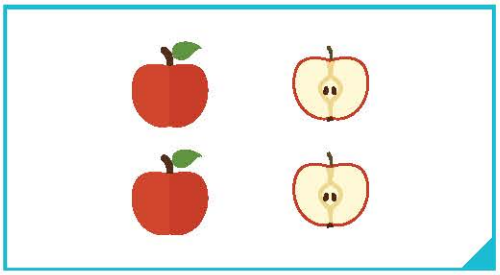

.....